Name _____ ID3 _ _ _

ECS 332: Principles of Communications	**2018/1**

HW 5 — Due: October 26, 4 PM

Lecturer: Prapun Suksompong, Ph.D.

Instructions

(a) This assignment has ~~12~~ 3 pages.

(b) (1 pt) Work and write your answers **directly on these sheets** (not on other blank sheets of paper). Hard-copies are distributed in class.

(c) (1 pt) Write your first name and the last three digits of your student ID on the upper-right corner of this page.

(d) (8 pt) Try to solve all non-optional problems.

(e) Carefully write down all the steps that you have done to obtain your answers. You may not get full credit even when your answer is correct without showing how you get your answer.

Problem 1.

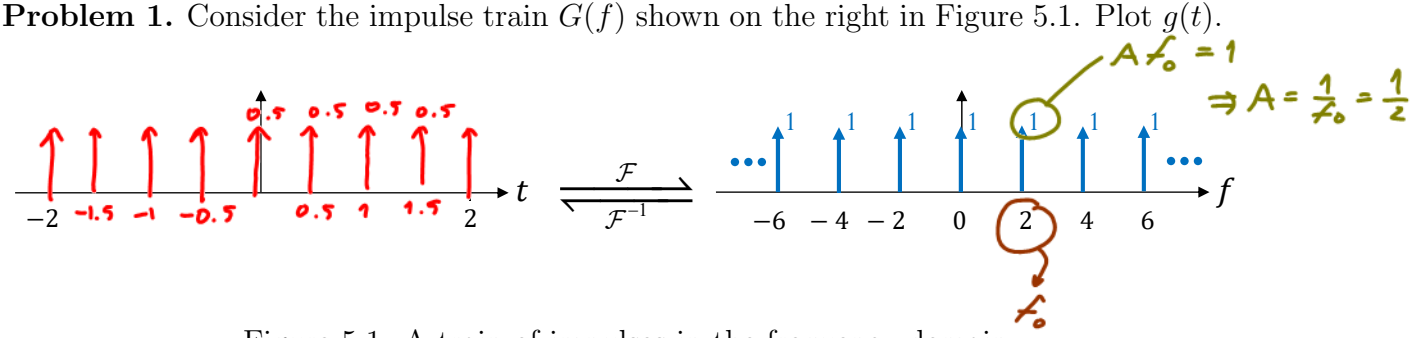

Figure 5.1: A train of impulses in the frequency domain

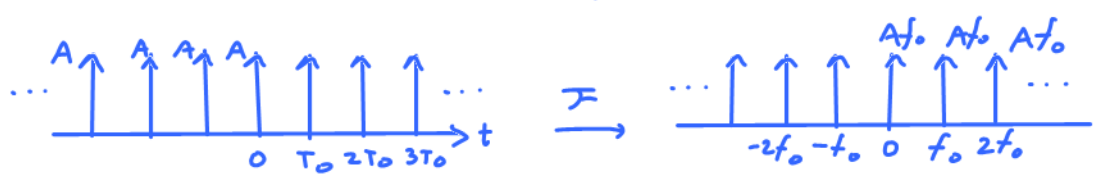

Consider the impulse train $G(f)$ shown on the right in Figure 5.1. Plot $g(t)$.

We know that

$$(*) \quad \sum_{k=-\infty}^{\infty} A\,\delta(t-kT_0) \xrightarrow{\mathcal{F}} \sum_{k=-\infty}^{\infty} A f_0\,\delta(f-kf_0) \qquad f_0 = \frac{1}{T_0}$$

Problem 2.

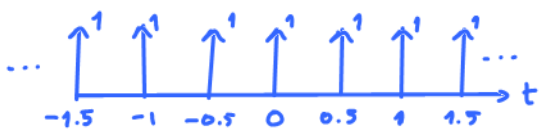

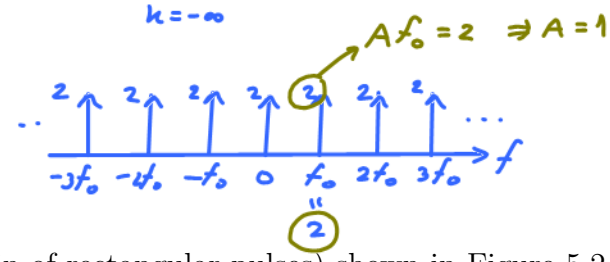

Consider a signal $r(t) = \sum_{k=-\infty}^{\infty} \overset{c_k}{2} \overbrace{e^{j4\pi kt}}^{e^{j2\pi(kf_0)t}}$. Plot $r(t)$ and $R(f)$.
Hint: Don't try to actually plot each complex-expo. func. and add them. It is quite hopeless to determine their combination.

$$r(t) = \sum_{k=-\infty}^{\infty} \overset{2}{2} e^{j2\pi(kf_0)t} \xrightarrow{\mathcal{F}} R(f) = \sum_{k=-\infty}^{\infty} 2\,\delta(f - kf_0)$$

Problem 3.

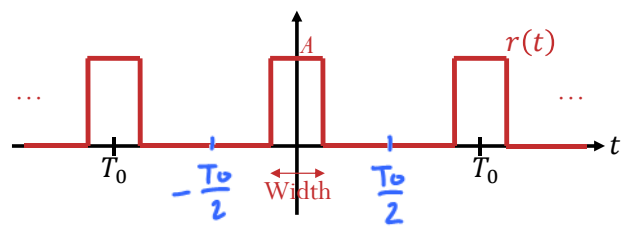

Figure 5.2: A train of rectangular pulses

Consider a "square" wave (a train of rectangular pulses) shown in Figure 5.2. Its values periodically alternates between two values A and 0 with period T_0. At $t = 0$, its value is A.

Some values of its Fourier series coefficients are provided in the table below:

k	-7	-6	-5	-4	-3	-2	-1	0	1	2	3	4	5	6	7
c_k	$-\frac{\sqrt{2}}{7\pi}$	$-\frac{1}{3\pi}$	$-\frac{\sqrt{2}}{5\pi}$	0	$\frac{\sqrt{2}}{3\pi}$	$\frac{1}{\pi}$	$\frac{\sqrt{2}}{\pi}$	$\frac{1}{2}$	$\frac{\sqrt{2}}{\pi}$	$\frac{1}{\pi}$	$\frac{\sqrt{2}}{3\pi}$	0	$-\frac{\sqrt{2}}{5\pi}$	$-\frac{1}{3\pi}$	$-\frac{\sqrt{2}}{7\pi}$

(a) Find its duty cycle.

When the duty cycle is $\frac{1}{n}$, the nth harmonic (along with its multiple) will be suppressed.

Here, $c_4 = 0$. So, duty cycle $= \frac{1}{4} = 25\%$.

By definition, duty cycle $= \frac{\text{width}}{T_0}$

(b) Find the value of A. (Hint: Use c_0.)

$$\frac{1}{2} = c_0 = \langle r(t) \rangle = \frac{1}{T_0}\int_{T_0} r(t)\,dt = \frac{A \times \text{width}}{T_0} = A \times \text{"duty cycle"}$$

$$A = \frac{c_0}{\text{duty cycle}} = \frac{1/2}{1/4} = 2$$

$g(t) * \delta(t) = g(t)$

$g(t) * \delta(t-\tau) = g(t-\tau)$

Extra Question

Here is an optional question for those who want more practice.

Problem 4 (M2011Q5)**.** In this question, you are provided with a partial proof of an important result in the study of Fourier transform. Your task is to figure out the quantities/-expressions inside the boxes labeled a,b,c, and d.

We start with a function $g(t)$. Then, we define $x(t) = \sum_{\ell=-\infty}^{\infty} g(t - \ell T)$. It is a sum that involves $g(t)$. What you will see next is our attempt to find another expression for $x(t)$ in terms of a sum that involves $G(f)$.

To do this, we first write $x(t)$ as $x(t) = g(t) * \sum_{\ell=-\infty}^{\infty} \delta(t - \ell T)$. Then, by the convolution-in-time property, we know that $X(f)$ is given by

$$X(f) = G(f) \times \overset{\frac{1}{T}}{\boxed{a}} \sum_{\ell=-\infty}^{\infty} \delta\left(f + \overset{-\ell\frac{1}{T}}{\boxed{b}}\right)$$

We can get $x(t)$ back from $X(f)$ by the inverse Fourier transform formula: $x(t) = \int_{-\infty}^{\infty} X(f) e^{j2\pi ft} df$. After plugging in the expression for $X(f)$ from above, we get

$$x(t) = \int_{-\infty}^{\infty} e^{j2\pi ft} G(f) \boxed{a} \sum_{\ell=-\infty}^{\infty} \delta\left(f + \boxed{b}\right) df$$

$$= \boxed{a} \int_{-\infty}^{\infty} \sum_{\ell=-\infty}^{\infty} e^{j2\pi ft} G(f) \delta\left(f + \boxed{b}\right) df.$$

$\int_{-\infty}^{\infty} y(f)\, \delta(f - f_0)\, df = y(f_0)$

By interchanging the order of summation and integration, we have

$$x(t) = \boxed{a} \sum_{\ell=-\infty}^{\infty} \int_{-\infty}^{\infty} e^{j2\pi ft} G(f) \delta\left(f + \boxed{b}\right) df.$$

We can now evaluate the integral via the sifting property of the delta function and get

$$x(t) = \boxed{a} \sum_{\ell=-\infty}^{\infty} e^{\overset{j2\pi\frac{\ell}{T}t}{\boxed{c}}} G\left(\overset{\frac{\ell}{T}}{\boxed{d}}\right).$$